Tell Time (Half Hour)

Write the time shown on the clock or draw the missing hands on the clock.

1. 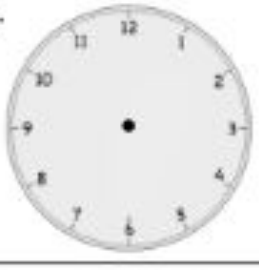 10 o'clock	2. 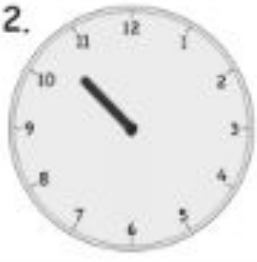 half past 10
3. 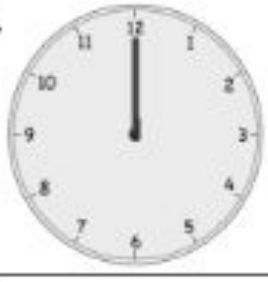 8 o'clock	4. 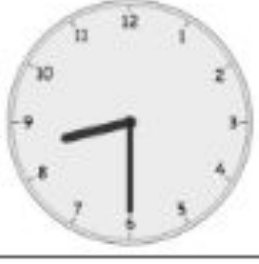 _____
5. 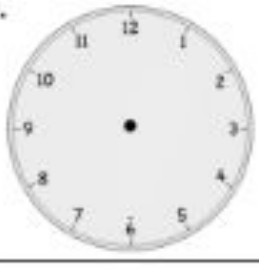 3 o'clock	6. 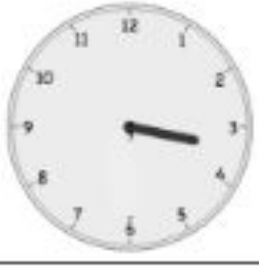 half past 3
7. 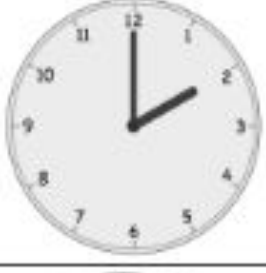 _____	8. 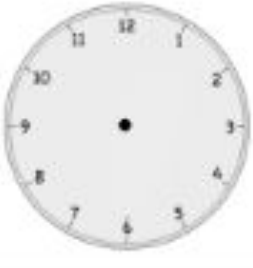 half past 6
9. 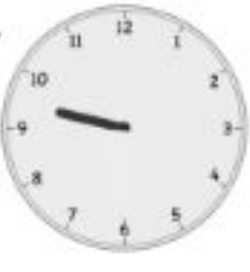 half past 9	10. 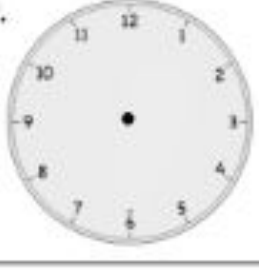 4 o'clock

Tell Time (Half Hour)

Write the time shown on the clock or draw the missing hands on the clock.

1. 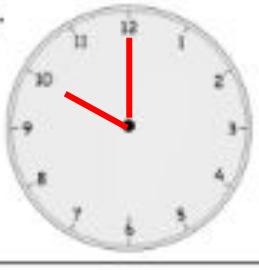 10 o'clock	2. 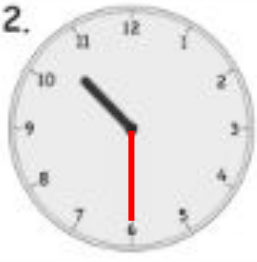 half past 10
3. 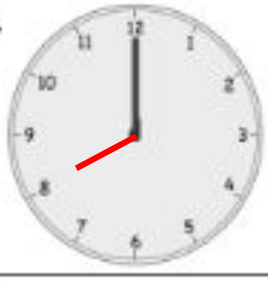 8 o'clock	4. 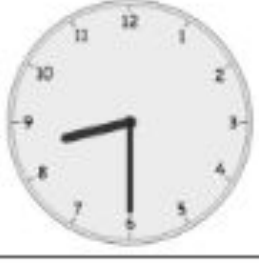 half past 8
5. 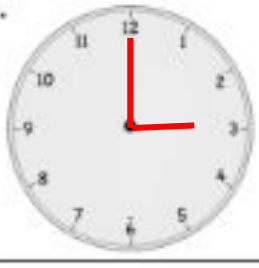 3 o'clock	6. 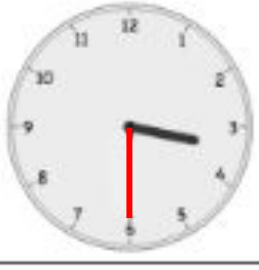 half past 3
7. 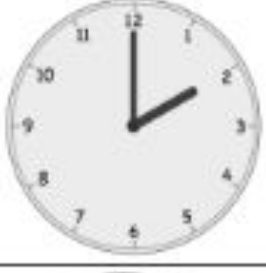 2 o'clock	8. 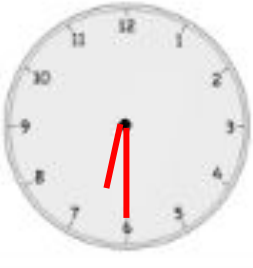 half past 6
9. 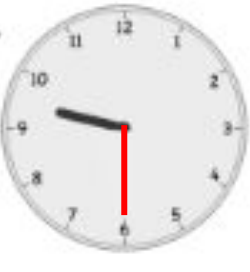 half past 9	10. 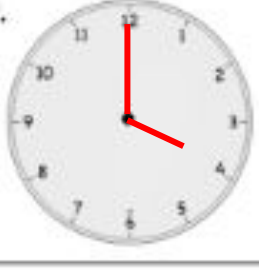 4 o'clock