Subtraction Word Problems Worksheets

Read the story. Complete the number sentence and statement.

1.

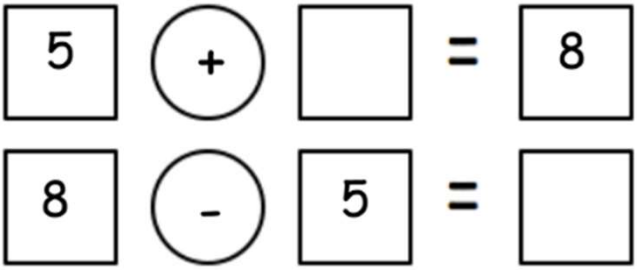

Kate and Nana were baking cookies. They made 5 heart-shaped cookies and then made some square cookies. They made 8 cookies altogether. How many square cookies did they make?

They made _____ square cookies.

2.

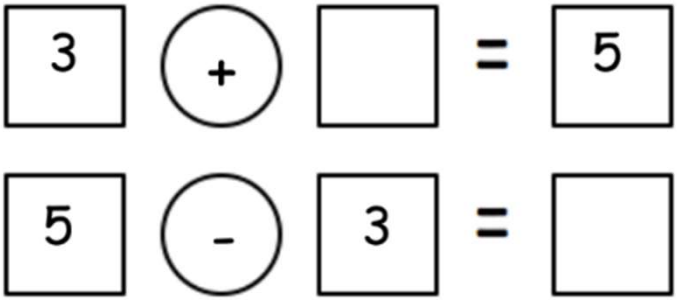

Jill was given a total of 5 flowers for her birthday. She put 3 in one vase and the rest in another vase. How many flowers did she put in the other vase?

She put _____ flowers in the other vase.

Subtraction Word Problems Worksheets

Read the story. Complete the number sentence and statement.

1. Kate and Nana were baking cookies. They made 5 heart-shaped cookies and then made some square cookies. They made 8 cookies altogether. How many square cookies did they make?

$$\boxed{5} \; + \; \boxed{3} = \boxed{8}$$

$$\boxed{8} \; - \; \boxed{5} = \boxed{3}$$

They made ___3___ square cookies.

2. Jill was given a total of 5 flowers for her birthday. She put 3 in one vase and the rest in another vase. How many flowers did she put in the other vase?

$$\boxed{3} \; + \; \boxed{2} = \boxed{5}$$

$$\boxed{5} \; - \; \boxed{3} = \boxed{2}$$

She put ___2___ flowers in the other vase.