Subtracting Objects

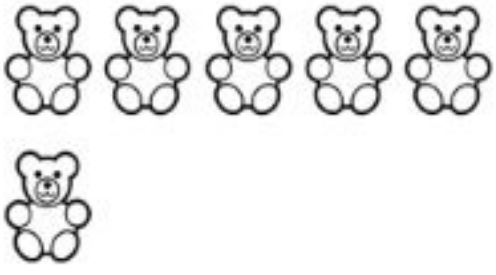

Cross out the bears to match the number sentences.

6 - 1 = 5

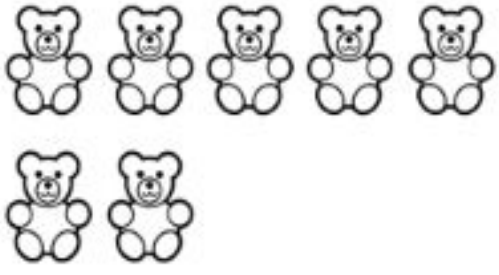

7 - 2 = 5

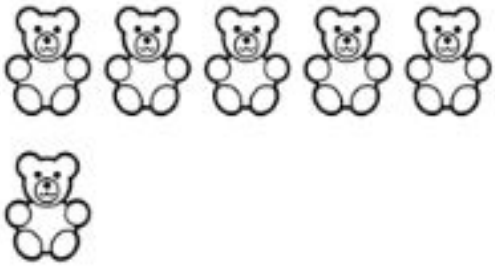

6 - 4 = 2

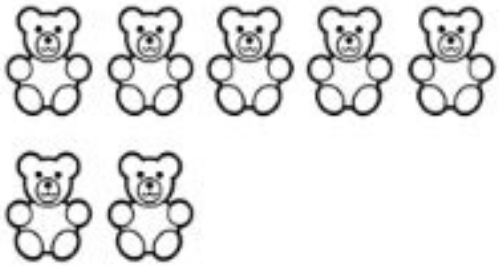

7 - 3 = 4

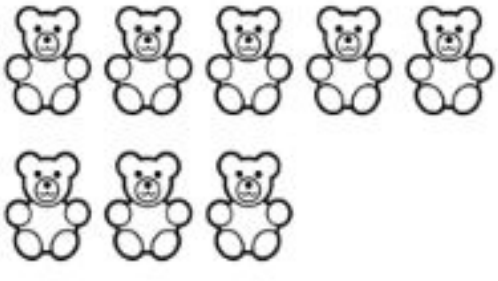

8 - 1 = 7

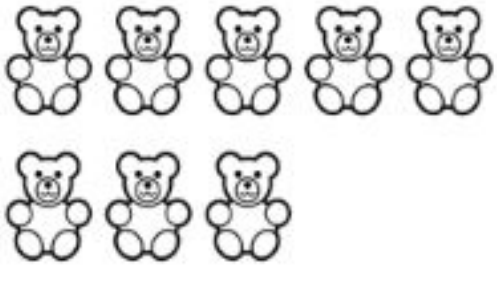

8 - 2 = 6

Go to onlinemathlearning.com for more worksheets