Rounding Worksheets

Round the weight of each item to the nearest 10 grams. Draw number lines to model your thinking.

	Number Line	Round to the nearest 10 grams:
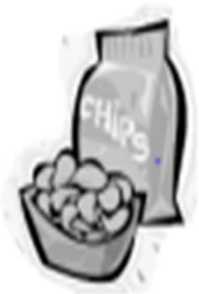 36 grams		
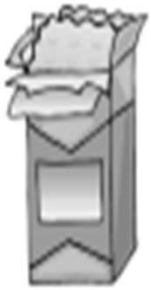 52 grams		
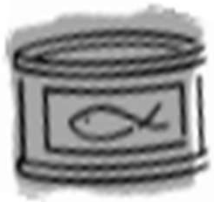 142 grams		

Rounding Worksheets

Round the weight of each item to the nearest ten grams. Draw numbers lines to model your thinking.

	Number line	Round to the nearest ten grams
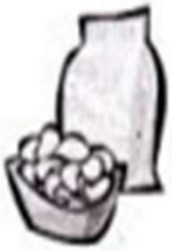 36 grams	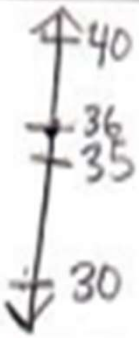	36g ≈ 40g
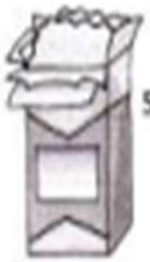 52 grams	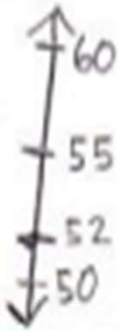	52g ≈ 50g
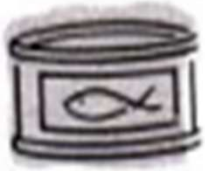 142 grams	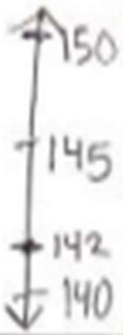	142g ≈ 140g