One More Than

Write the missing number. Draw objects to show the numbers.

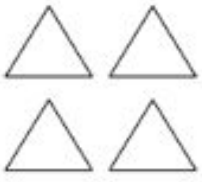	5	6
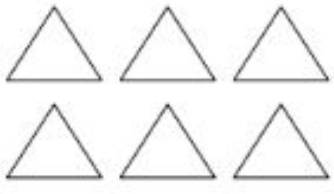	7	8
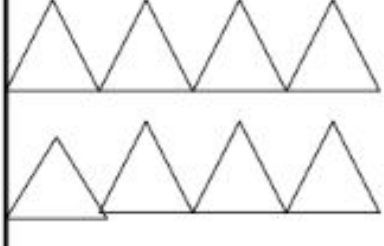	9	10

Go to onlinemathlearning.com for more worksheets