More or Less

Count the objects in each line. Write how many in the box. Then, fill in the blanks below.

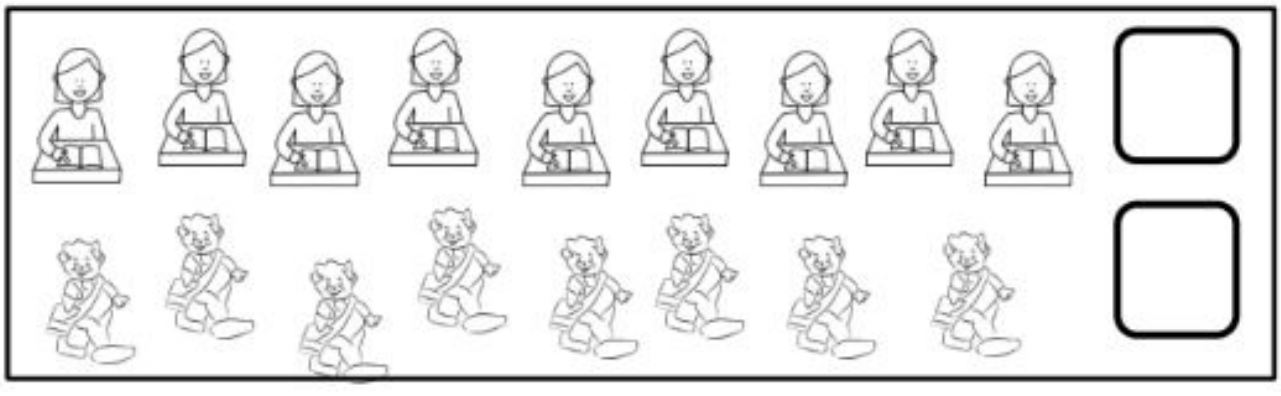

_____ is less than_____.

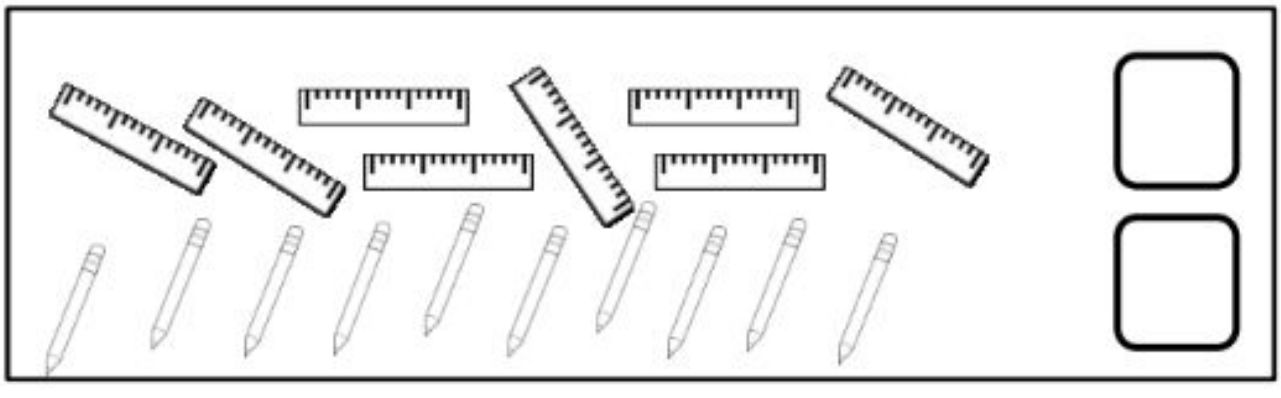

_____ is less than _____.

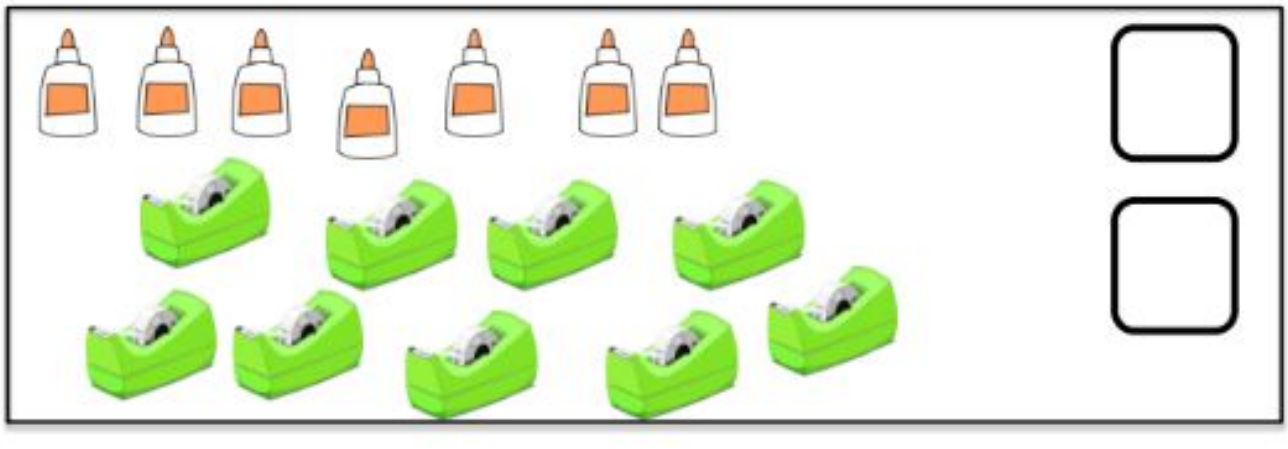

_____is less than _____.

Go to onlinemathlearning.com for more worksheets