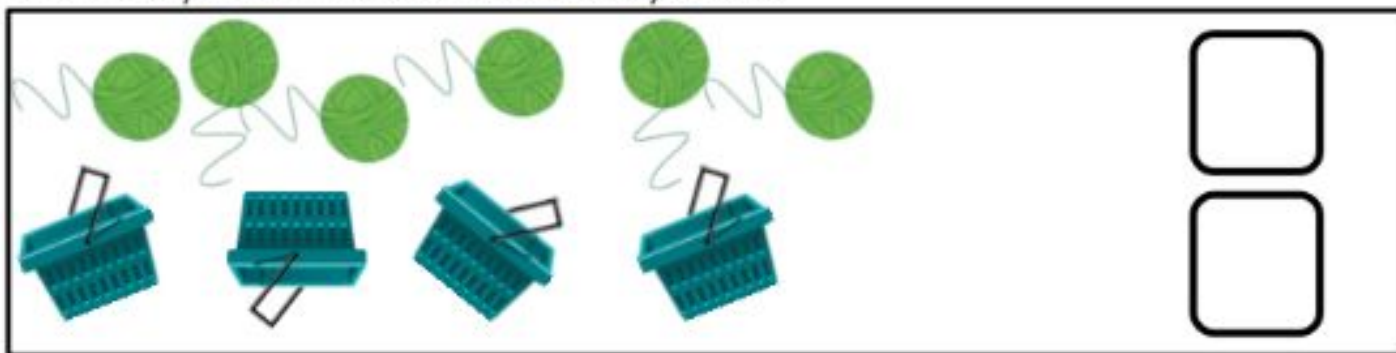



## More or Less


Count the objects in each line. Write how many in the box. Then, fill in the blanks below. Use your words *less than* out loud as you work.



\_\_\_\_\_ is less than \_\_\_\_\_.



\_\_\_\_\_ is less than \_\_\_\_\_.



\_\_\_\_\_ is less than \_\_\_\_\_.

Go to [onlinemathlearning.com](https://www.onlinemathlearning.com) for more worksheets