Make 10 Strategy Worksheets

(One Addend is 8)

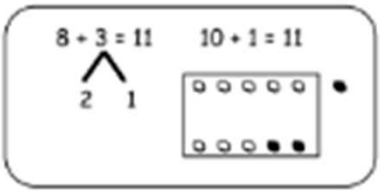

Solve. Make math drawings using the ten-frame to show how you made ten to solve.

1. 8 + 4 = ____ ____ + ____ = ____

2. 8 + 6 = ____ ____ + ____ = ____

3. 7 + 8 = ____ ____ + ____ = ____

Make 10 Strategy Worksheets

(One Addend is 8)

4. Make math drawings using ten-frames to solve. Circle the true number sentences. Write an X to show number sentences that are not true.

a. 8 + 4 = 10 + 2

b. 10 + 6 = 8 + 8

c. 7 + 8 = 10 + 6

d. 5 + 10 = 5 + 8

e. 2 + 10 = 8 + 3

f. 8 + 9 = 10 + 7

Make 10 Strategy Worksheets

(One Addend is 8)

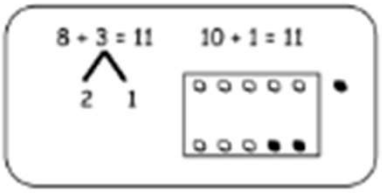

Solve. Make math drawings using the ten-frame to show how you made ten to solve.

1. 8 + 4 = 12

2 2

10 + 2 = 12

2. 8 + 6 = 14

2 4

10 + 4 = 14

3. 7 + 8 = 15

5 2

5 + 10 = 15

Make 10 Strategy Worksheets

(One Addend is 8)

4. Make math drawings using ten-frames to solve. Circle the true number sentences.

Write an X to show number sentences that are not true.

a. 8 + 4 = 10 + 2

2 2

b. 10 + 6 = 8 + 8

2 6

c. 7 + 8 = 10 + 6 ✗

5 2

d. 5 + 10 = 5 + 8 ✗

e. 2 + 10 = 8 + 3 ✗

f. 8 + 9 = 10 + 7