Area Worksheets
(Rectangles)

2.

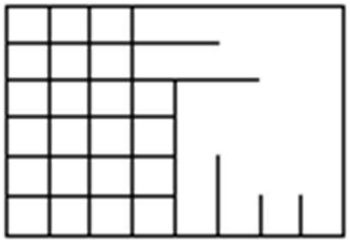

Sheena skip-counts by sixes to find the total square units in the rectangle below. She says there are 42 square units. Is she right? Explain your answer.

3.

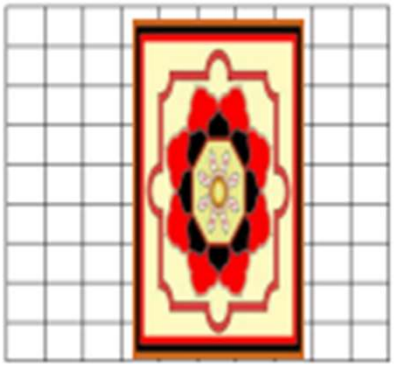

The tile floor in Brandon's living room has a rug on it as shown below. How many square tiles are on the floor, including the tiles under the rug?

4.

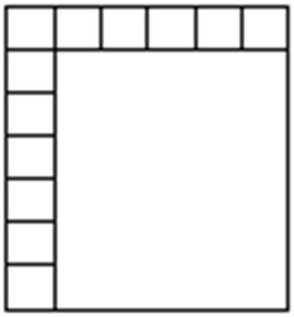

Abdul is creating a stained glass window with square-inch glass tiles as shown below. How many more square-inch glass tiles does Abdul need to finish his glass window? Explain your answer.

Area Worksheets
(Rectangles)

2.

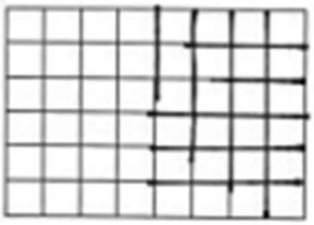

Sheena skip-counts by sixes to find the total square units in the rectangle below. She says there are 42 square units. Is she right? Explain your answer.

Sheena is incorrect. There are 8 sixes, which is 48 square units.

3.

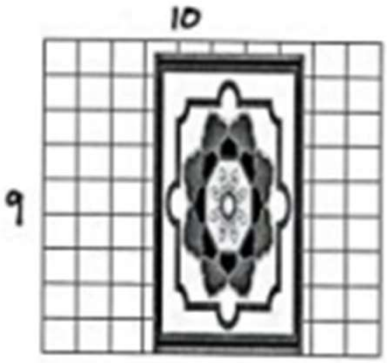

The tile floor in Brandon's living room has a rug on it as shown below. How many square tiles are on the floor, including the tiles under the rug?

$9 \times 10 = 90$

There are 90 square tiles on the floor.

4.

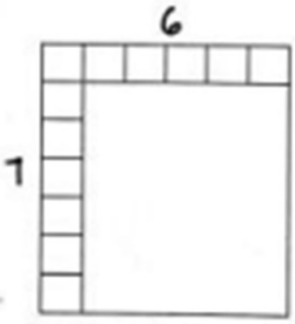

Abdul is creating a stained glass window with square-inch glass tiles as shown below. How many more square-inch glass tiles does Abdul need to finish his glass window? Explain your answer.

$7 \times 6 = 42$

Abdul needs a total of 42 square inch glass tiles.

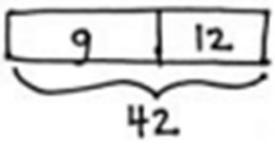

He already put down 12 tiles.

g = number of glass tiles needed

$42 - 12 = g$

$g = 30$

Abdul needs 30 more square inch glass tiles.