Greater or Less Worksheets

Circle the set that is greater for each pair.

1.

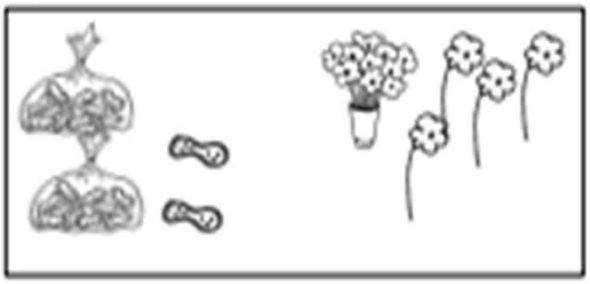

2.

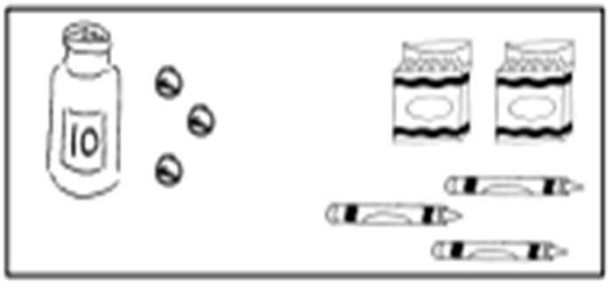

Circle the number that is *greater* for each pair.

3. 3 tens 8 ones 3 tens 9 ones

4. 25 35

Circle the set that is less for each pair.

5.

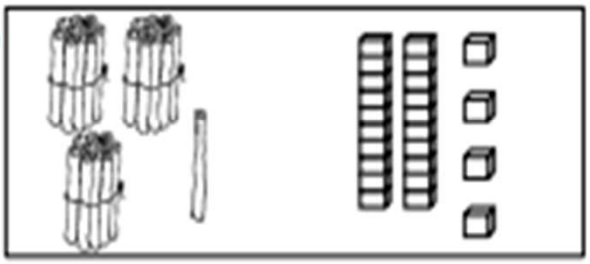

6.

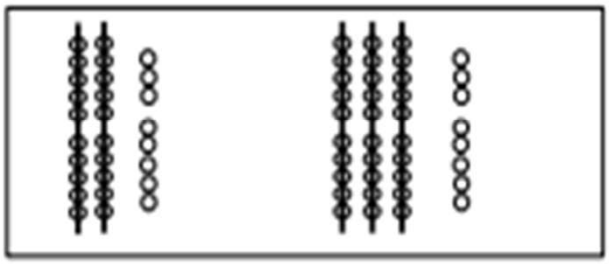

Circle the number that is *less* for each pair.

7. 2 tens 7 ones 3 tens 7 ones

8. 22 29

Greater or Less Worksheets

Circle the set that is greater for each pair.

1.

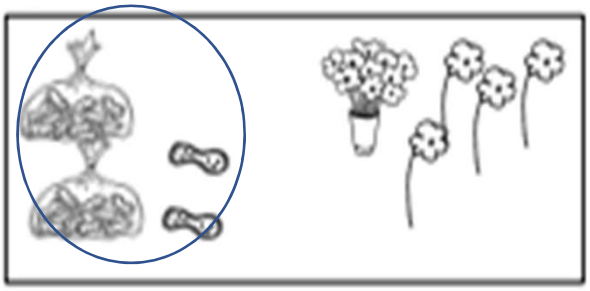

2.

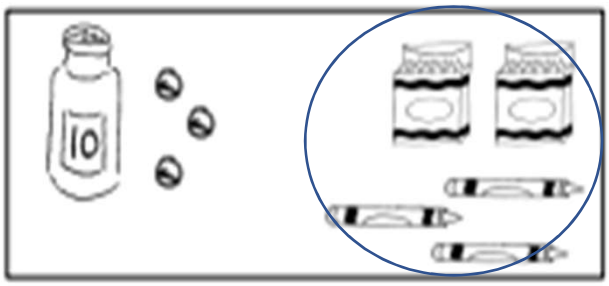

Circle the number that is *greater* for each pair.

3. 3 tens 8 ones | 3 tens 9 ones

4. 25 | 35

Circle the set that is less for each pair.

5.

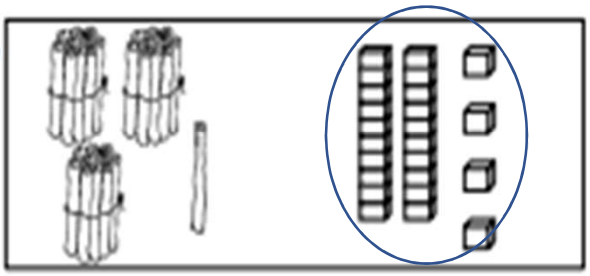

6.

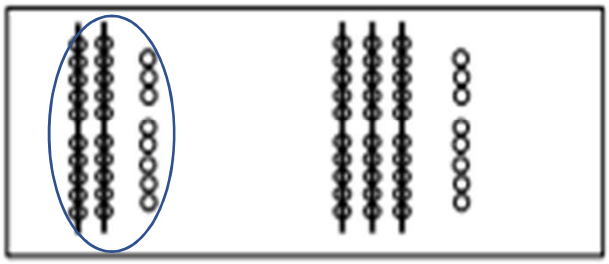

Circle the number that is *less* for each pair.

7. 2 tens 7 ones | 3 tens 7 ones

8. 22 | 29