“Fact Family 10” Worksheets

Name _____ Date _____

1. Add or subtract. Complete the number bond for each set.

9 + 1 = _____

1 + 9 = _____

10 – 1 = _____

10 – 9 = _____

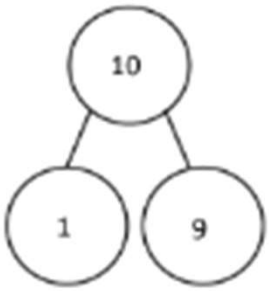

8 + 2 = _____

2 + 8 = _____

10 – 2 = _____

10 – 8 = _____

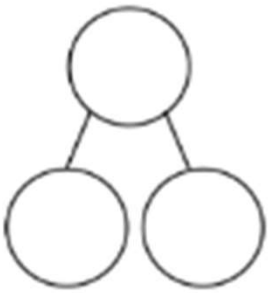

2. Solve. Draw a number bond for each set.

6 + 4 = _____

4 + 6 = _____

10 – 4 = _____

10 – 6 = _____

3 + 7 = _____

7 + 3 = _____

10 – 7 = _____

10 – 3 = _____

3. Solve.

10 = 7 + _____

10 = 3 + _____

10 = 5 + _____

10 = 2 + _____

10 = _____ + 8

10 = _____ + 4

10 = _____ + 6

10 = _____ + 1

“Fact Family 10” Worksheets

Name _____ Date _____

1. Add or subtract. Complete the number bond for each set.

9 + 1 = 10

1 + 9 = 10

10 – 1 = 9

10 – 9 = 1

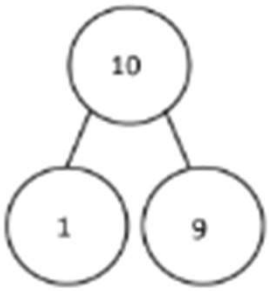

8 + 2 = 10

2 + 8 = 10

10 – 2 = 8

10 – 8 = 2

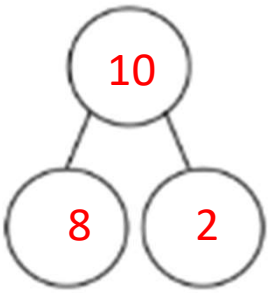

2. Solve. Draw a number bond for each set.

6 + 4 = 10

4 + 6 = 10

10 – 4 = 6

10 – 6 = 4

3 + 7 = 10

7 + 3 = 10

10 – 7 = 3

10 – 3 = 7

3. Solve.

10 = 7 + 3

10 = 3 + 7

10 = 5 + 5

10 = 2 + 8

10 = 2 + 8

10 = 6 + 4

10 = 4 + 6

10 = 9 + 1