Equivalent Fraction Worksheets

Name _____ Date _____

1.

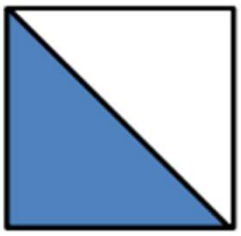

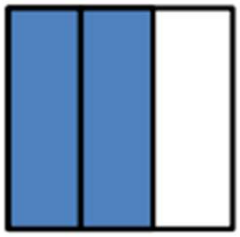

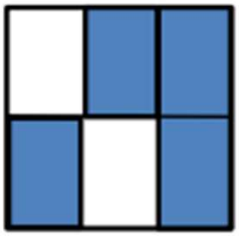

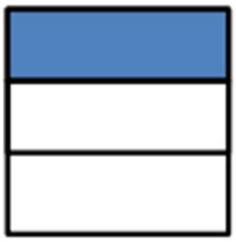

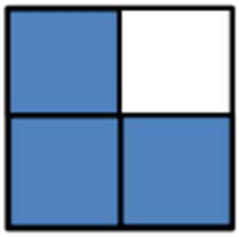

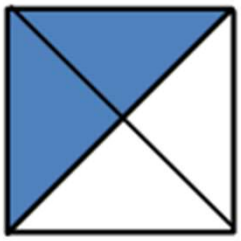

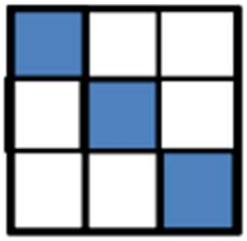

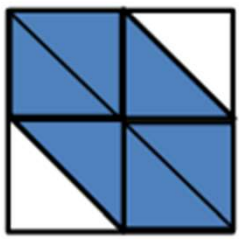

Write what fraction of the square is shaded in the blanks then match the equivalent fractions.

Equivalent Fraction Worksheets

1.

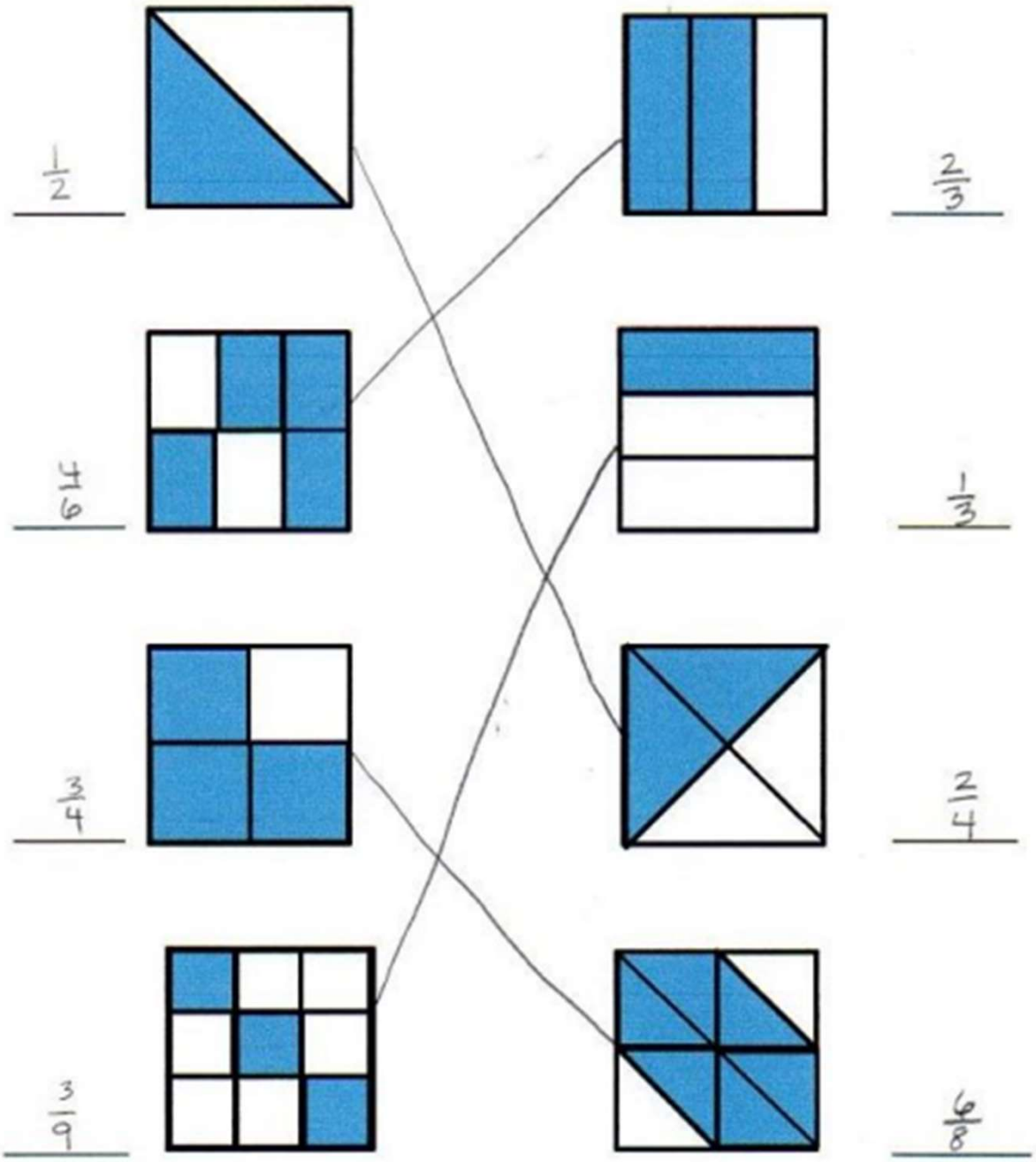

Write what fraction of the square is shaded in the blanks then match the equivalent fractions.