Money Worksheets

Write the values of the coins (quarters, dimes, nickels & pennies).

8.

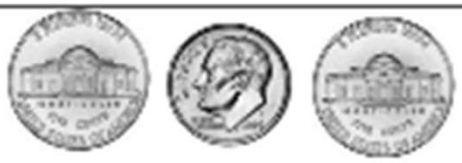

_____

9.

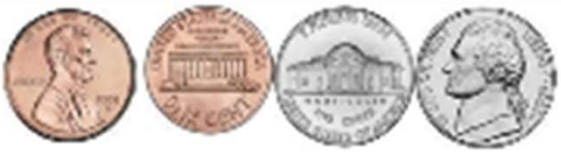

_____

10.

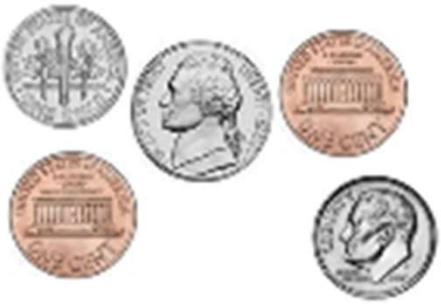

_____

11.

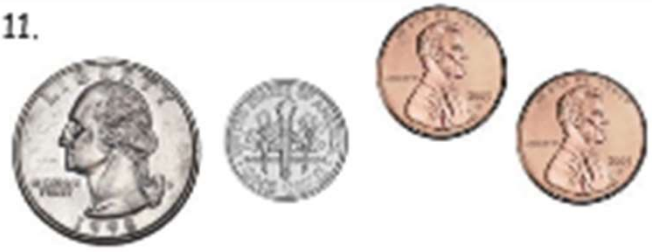

_____

12.

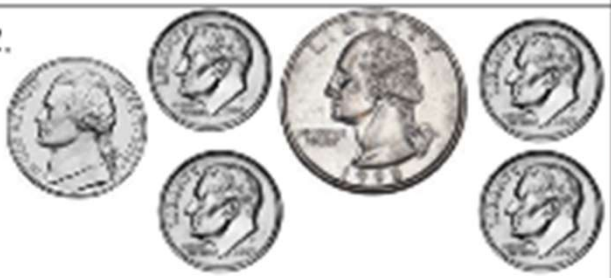

_____

13.

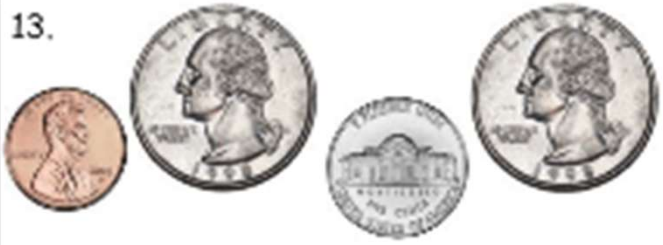

_____

14.

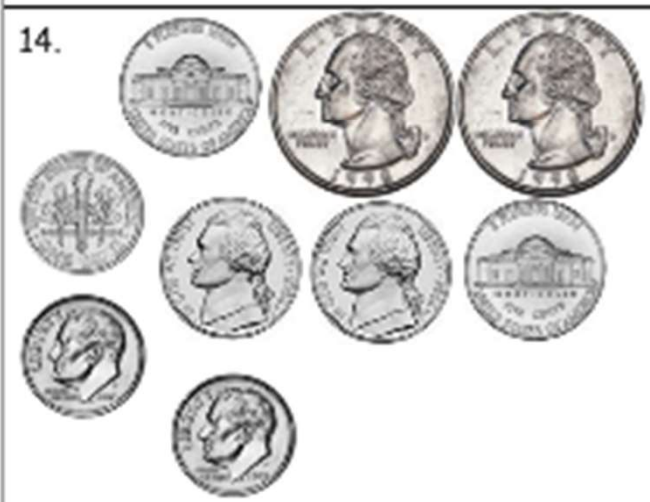

_____

15.

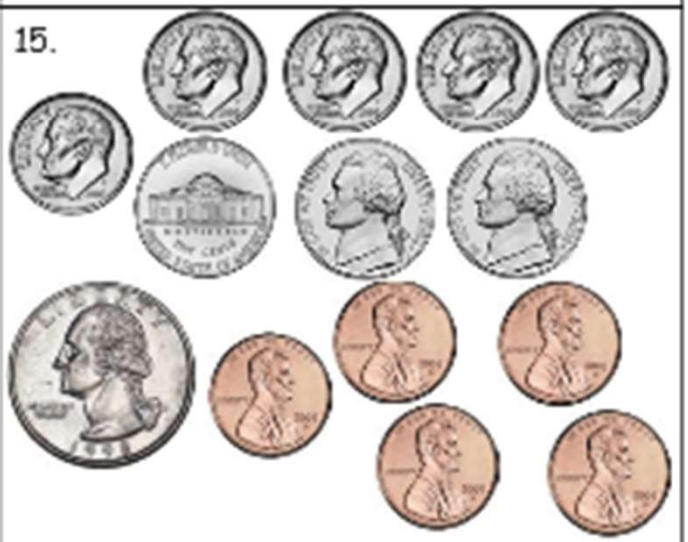

_____

Go to onlinemathlearning.com for more free math resources

Money Worksheets

Write the values of the coins (quarters, dimes, nickels & pennies).

8.

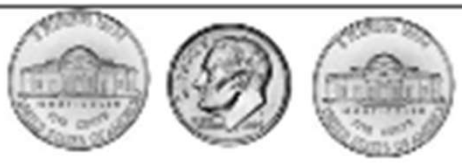

20 ¢

9.

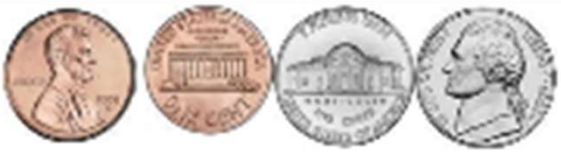

12 ¢

10.

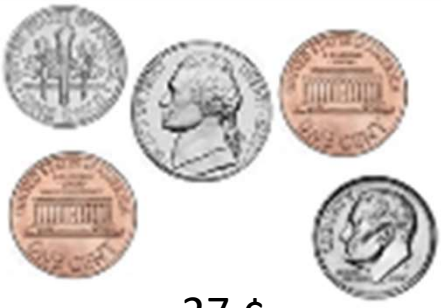

27 ¢

11.

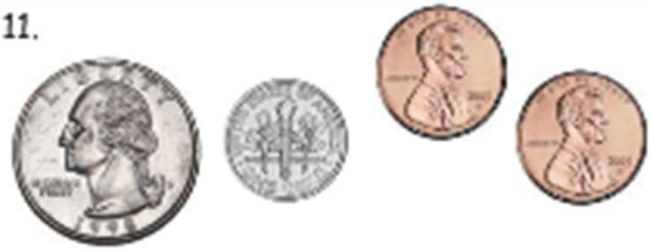

37 ¢

12.

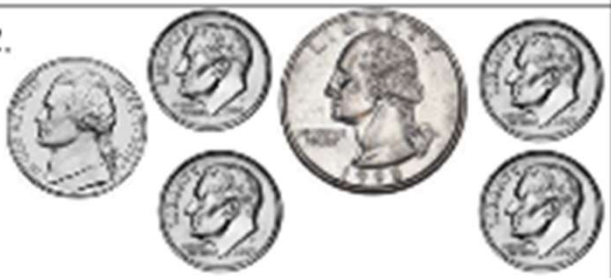

70 ¢

13.

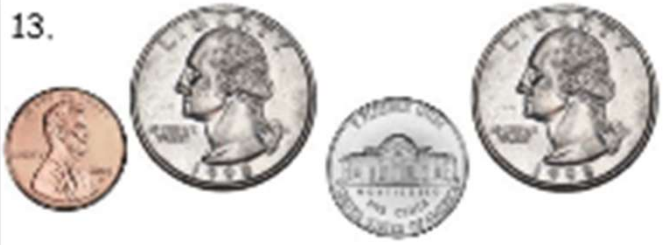

56 ¢

14.

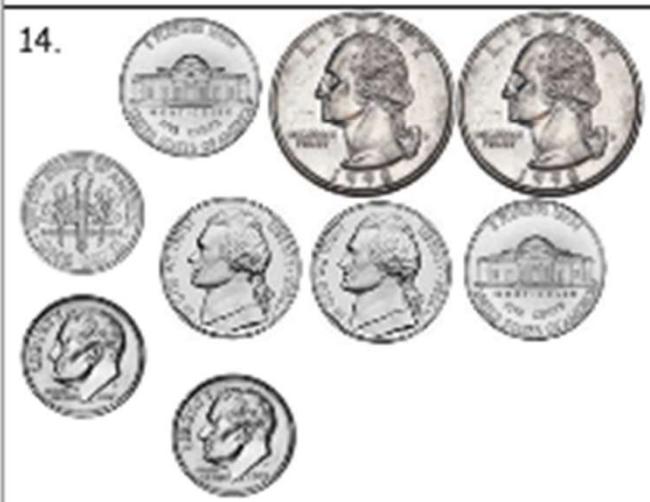

100 ¢ = $ 1

15.

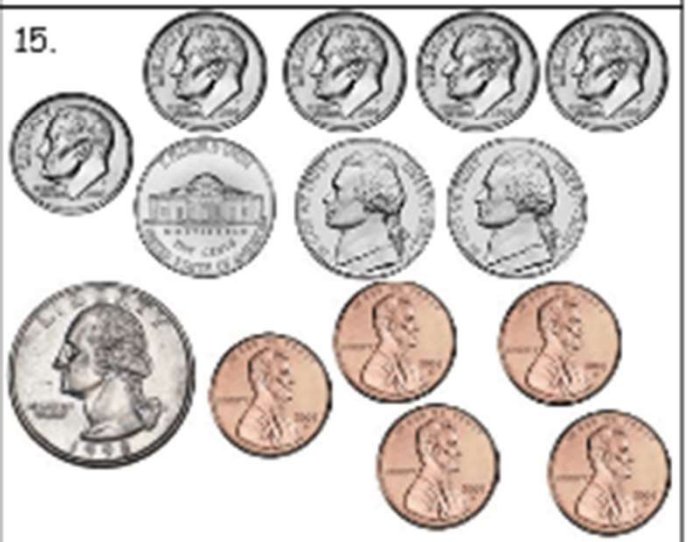

95 ¢

Go to onlinemathlearning.com for more free math resources