Money Worksheets

Write the values of the coins (quarters, dimes, nickels & pennies).

1. 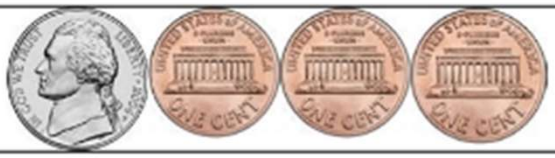	_____
2. 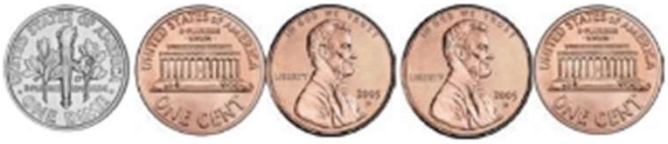	_____
3. 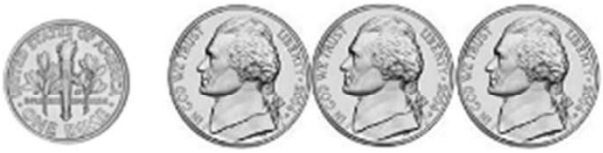	_____
4. 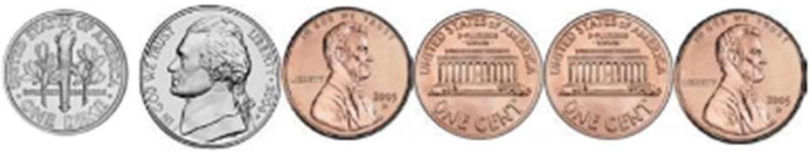	_____
5. 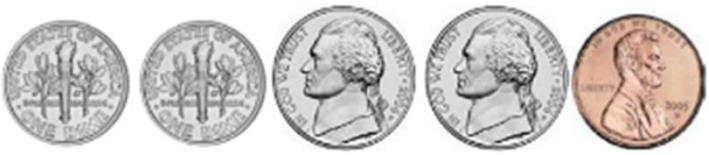	_____
6. 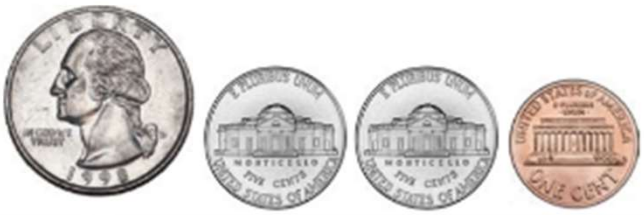	_____
7. 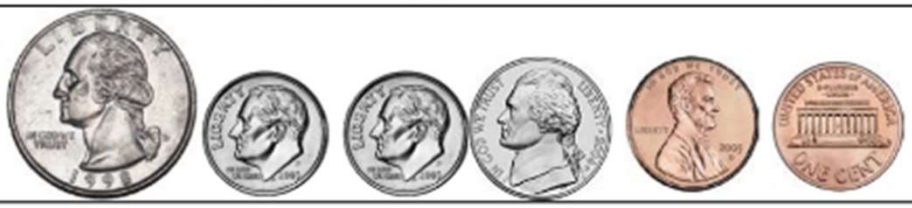	_____

Money Worksheets

Write the values of the coins (quarters, dimes, nickels & pennies).

1. 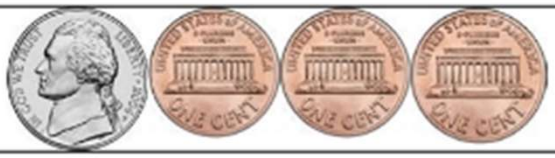	8 ¢
2. 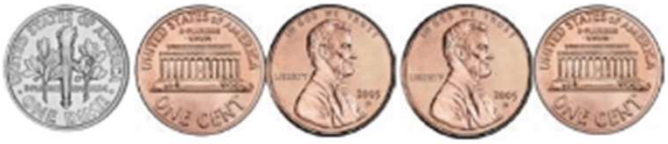	14 ¢
3. 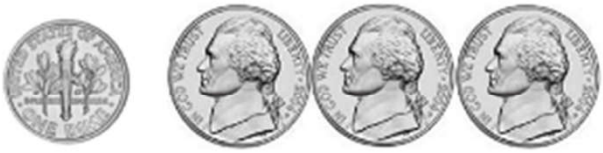	25 ¢
4. 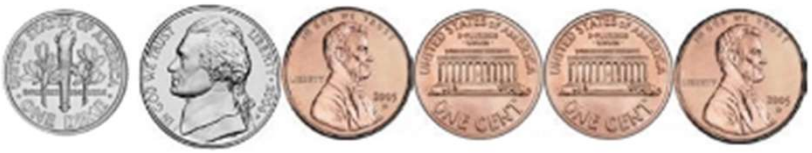	19 ¢
5. 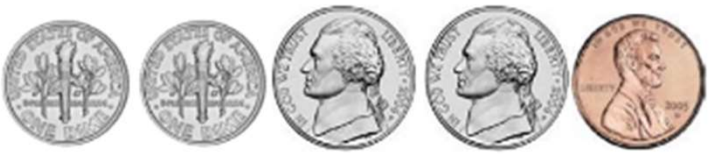	31 ¢
6. 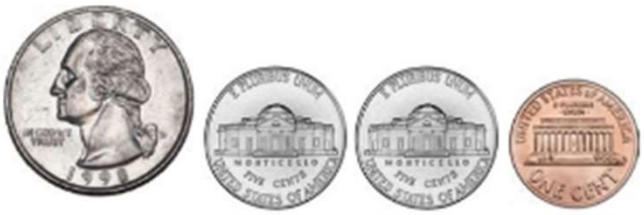	36 ¢
7. 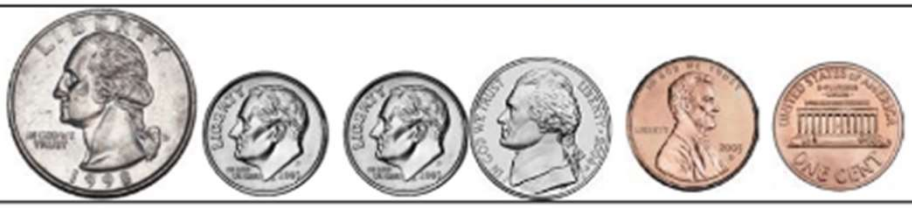	52 ¢