Counting Objects up to 5

Count. Circle the number that tells how many.

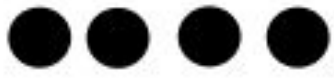	4	5
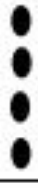	4	5
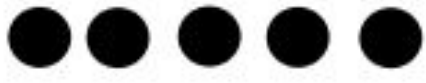	4	5
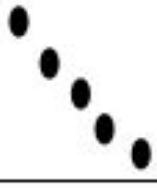	4	5
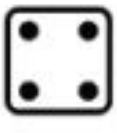	4	5
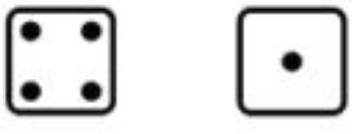	4	5
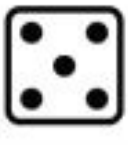	4	5

Go to onlinemathlearning.com for more worksheets