Comparison Word Problem Worksheets

Name _____ Date _____

Sample Tape Diagram

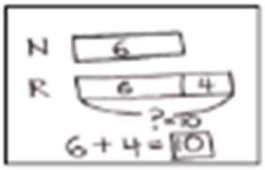

Read the word problem.
Draw a tape diagram or double tape diagram and label.
Write a number sentence and a statement that matches the story.

1. Tony is reading a book with 16 pages. Maria is reading a book that has 10 pages. How much longer is Tony's book than Maria's book?

_____

2. Shanika built a block tower using 14 blocks. Tamra built a tower by using 5 more blocks than Shanika. How many blocks did Tamra use to build her tower?

_____

3. Darnel walked 10 minutes to get to Kiana's house. The next day, Kiana took a shortcut and walked to Darnel's house in 8 minutes. How much shorter in time was Kiana's walk?

Comparison Word Problem Worksheets

4. Lee read 16 pages in a book. Kim read 4 fewer pages in her book. How many pages did Kim read?

---

5. Nikil's soccer team has 13 players. Nikil has 4 fewer players on his team than Rose's team. How many players are on Rose's team?

---

6. After dinner, Darnel washed 15 spoons. He washed 9 more spoons than forks. How many forks did Darnel wash?

Comparison Word Problem Worksheets

1.

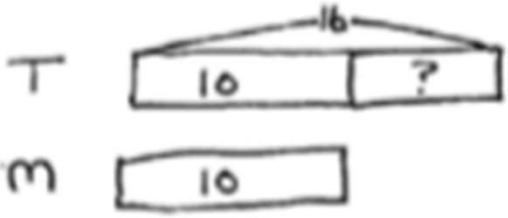

Tony is reading a book with 16 pages. Maria is reading a book that has 10 pages. How much longer is Tony's book than Maria's book?

$16 - 10 = \boxed{6}$

Tony's book is 6 pages longer

2.

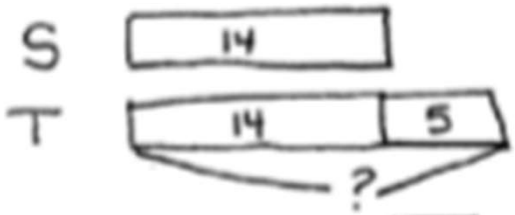

Shanika built a block tower using 14 blocks. Tamra built a tower by using 5 more blocks than Shanika. How many blocks did Tamra use to build her tower?

$14 + 5 = \boxed{19}$

Tamra used 19 blocks.

3.

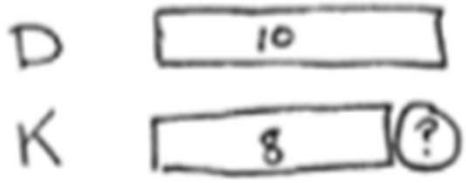

Darnel walked 10 minutes to get to Kiana's house. The next day, Kiana took a shortcut and walked to Darnel's house in 8 minutes. How much shorter in time was Kiana's walk?

$8 + \boxed{2} = 10$

Kiana's walk is 2 minutes shorter

Comparison Word Problem Worksheets

4.

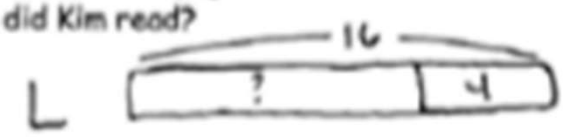

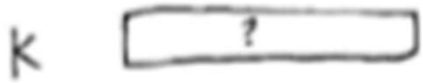

Lee read 16 pages in a book. Kim read 4 fewer pages in her book. How many pages did Kim read?

Kim read 12 pages.

$16 - 4 = \boxed{12}$

5. Nikil's soccer team has 13 players. Nikil has 4 fewer players on his team than Rose's team. How many players are on Rose's team?

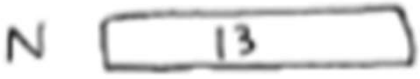

Rose has 17 players on her team.

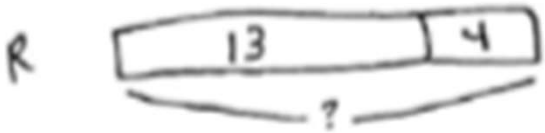

$13 + 4 = \boxed{17}$

6.

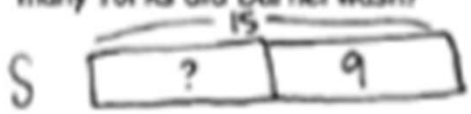

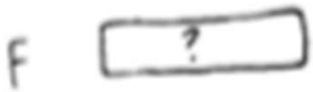

After dinner, Darnel washed 15 spoons. He washed 9 more spoons than forks. How many forks did Darnel wash?

Darnel washed 6 forks.

$15 - 9 = \boxed{6}$