Coin Worksheets (1st Grade)
Pennies, Nickels, Dimes

Name _____ Date _____

1.

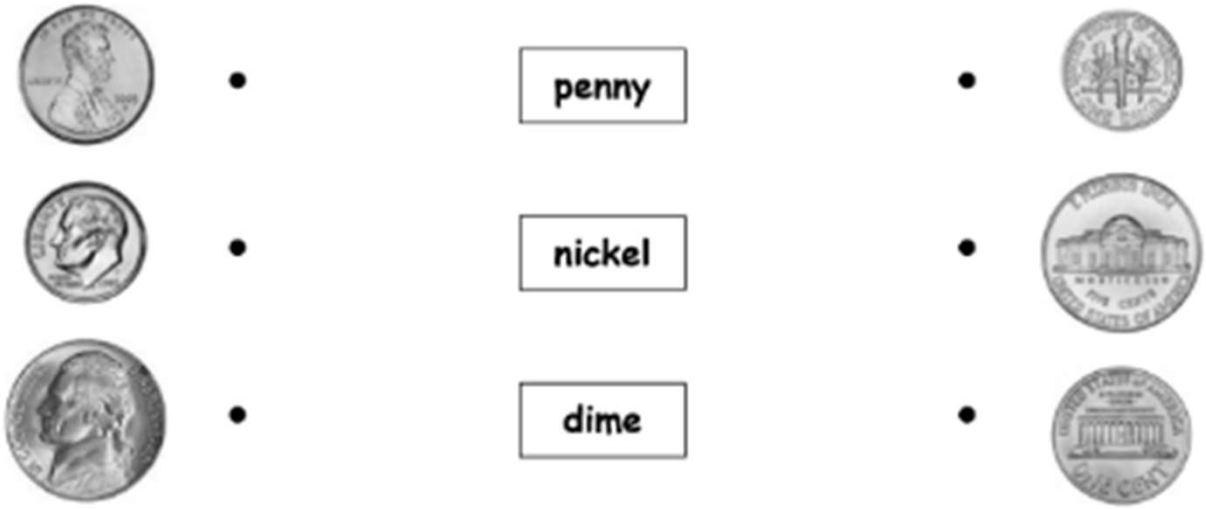

Match.

2. Cross off some pennies so the remaining pennies show the value of the coin to their left.

a.

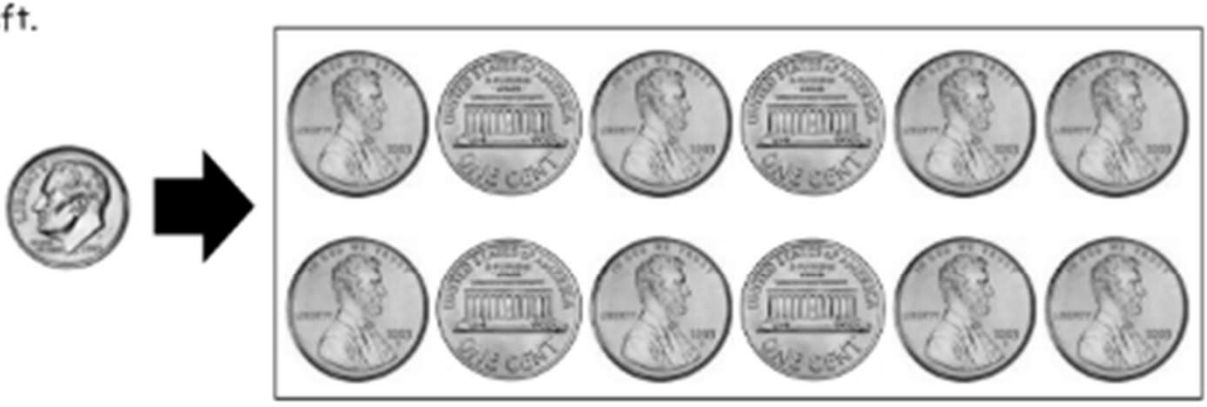

b.

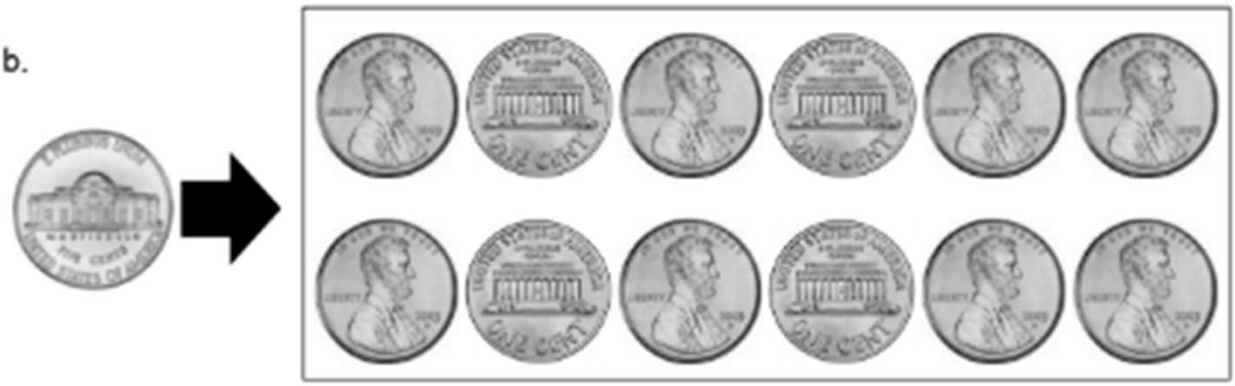

Coin Worksheets (1st Grade)
Pennies, Nickels, Dimes

3.

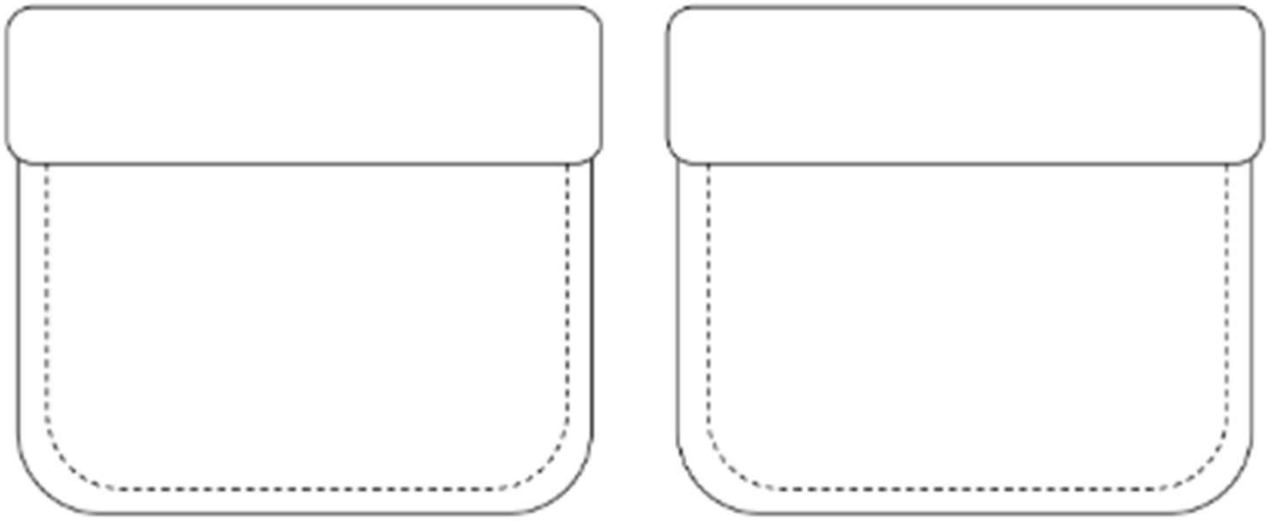

Maria has 5 cents in her pocket. Draw coins to show two different ways she could have 5 cents.

4. Solve. Draw a line to match the number sentence with the coin (or coins) that give the answer.

a.

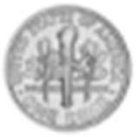

10 cents + 10 cents = _____ cents

b.

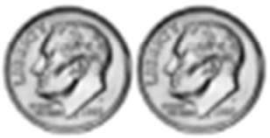

10 cents - 5 cents = _____ cents

c.

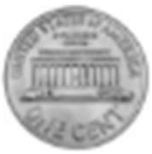

20 cents - 10 cents = _____ cents

d.

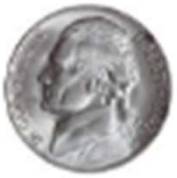

9 cents - 8 cents = _____ cents

Coin Worksheets (1st Grade)
Pennies, Nickels, Dimes

Name _____ Date _____

1.

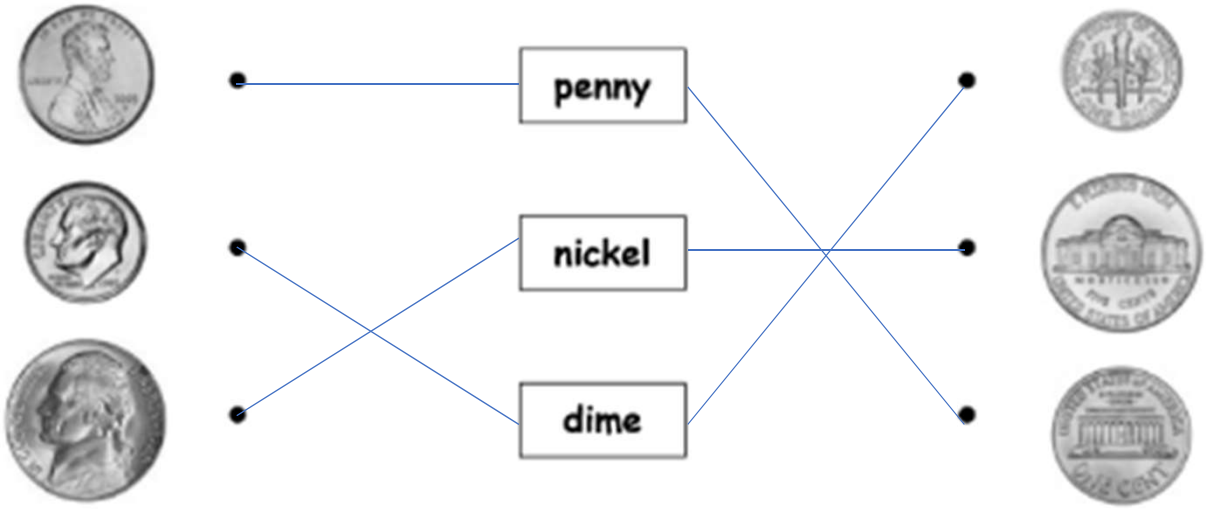

Match.

2. Cross off some pennies so the remaining pennies show the value of the coin to their left.

a.

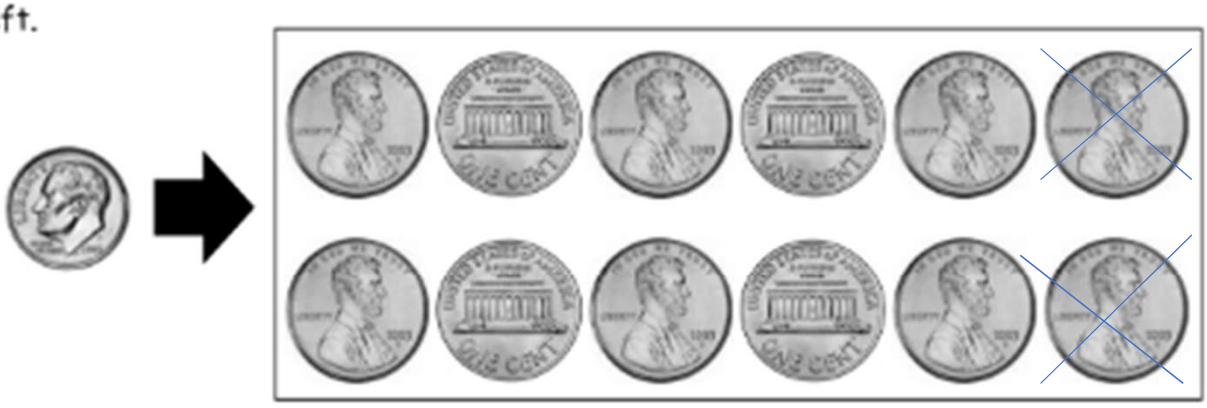

b.

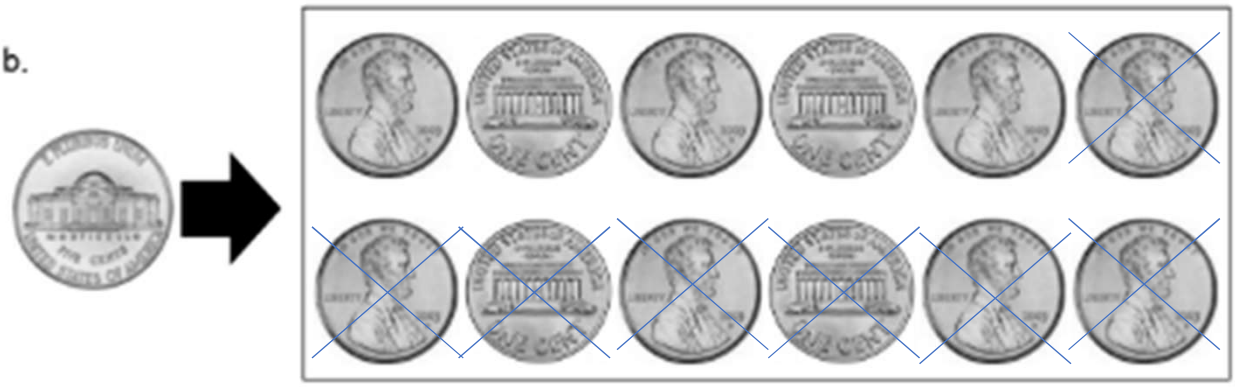

Coin Worksheets (1st Grade)
Pennies, Nickels, Dimes

3.

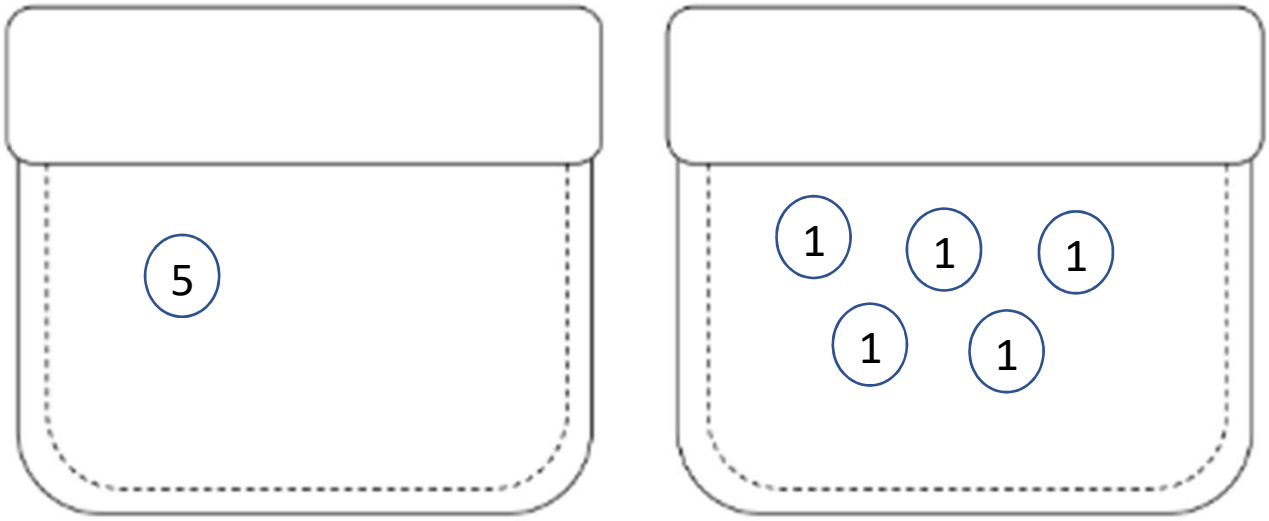

Maria has 5 cents in her pocket. Draw coins to show two different ways she could have 5 cents.

4.

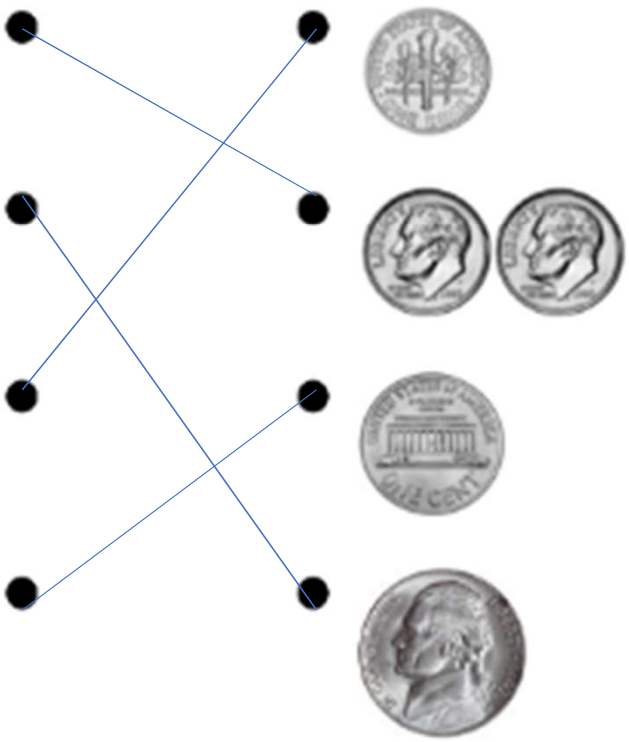

Solve. Draw a line to match the number sentence with the coin (or coins) that give the answer.

a. 10 cents + 10 cents = 20 cents

b. 10 cents - 5 cents = 5 cents

c. 20 cents - 10 cents = 10 cents

d. 9 cents - 8 cents = 1 cents