# Quadrilaterals Worksheets

Fill in the blanks.

a.

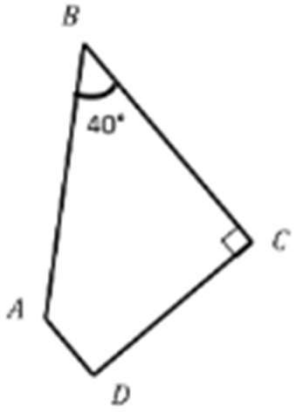

$ABCD$ is a trapezoid. Find the measurements listed below.

$\angle A$ = _____°

$\angle D$ = _____°

What other names does this figure have?

b.

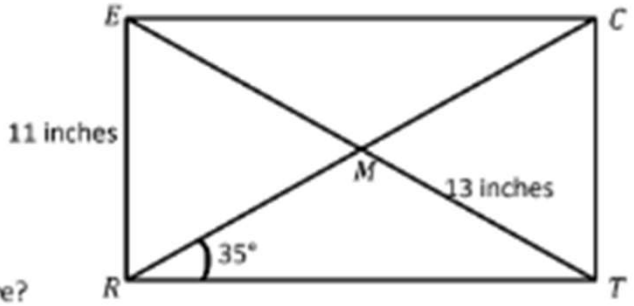

$RECT$ is a rectangle. Find the measurements listed below.

Line $TE$ = _____

Line $RC$ = _____

Line $CT$ = _____

$\angle ERM$ = _____°

$\angle CTR$ = _____°

What other names does this figure have?

c.

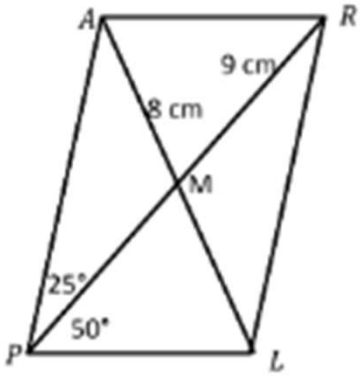

$PARL$ is a parallelogram. Find the measurements listed below.

Line $AL$ = _____

Line $PR$ = _____

$\angle ARL$ = _____°

$\angle PAR$ = _____°

$\angle RLP$ = _____°

What other names does this figure have?

# Quadrilaterals Worksheets

Fill in the blanks.

a.

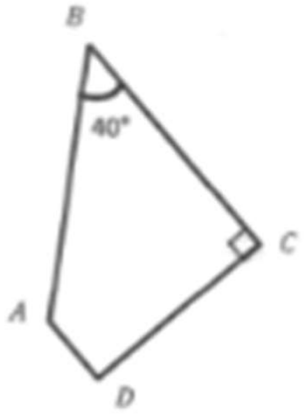

*ABCD* is a trapezoid. Find the measurements listed below.

$\angle A$ = 140 °

$\angle D$ = 90 °

What other names does this figure have?

Quadrilateral

b.

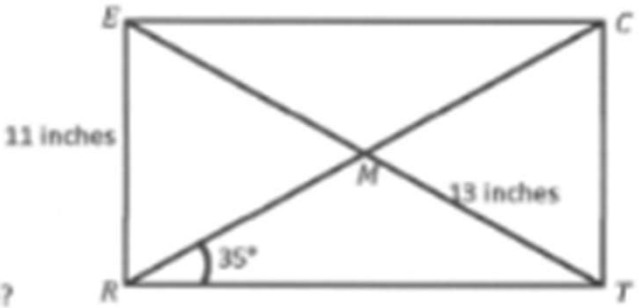

*RECT* is a rectangle. Find the measurements listed below.

*Line TE* = 26 inches

*Line RC* = 26 inches

*Line CT* = 11 inches

$\angle ERM$ = 55 °

$\angle CTR$ = 90 °

What other names does this figure have?

Quadrilateral
Trapezoid
Parallelogram

c.

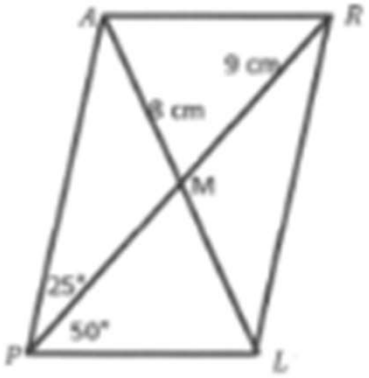

*PARL* is a parallelogram. Find the measurements listed below.

*Line AL* = 16 inches

*Line PR* = 18 inches

$\angle ARL$ = 75 °

$\angle PAR$ = 105 °

$\angle RLP$ = 105 °

What other names does this figure have?

Quadrilateral
Trapezoid