2-Step Word Problems
(4 Operations)

A box of 10 markers weighs 105 grams. If the empty box weighs 15 grams, how much does each marker weigh?

Mr. Perez buys 3 sets of cards. Each set comes with 18 striped cards and 12 polka dot cards. He uses 49 cards. How many cards does he have left?

Ezra earns $9 an hour working at a book store. She works for 7 hours each day on Mondays and Wednesdays. How much does Ezra earn each week?

2-Step Word Problems
(4 Operations)

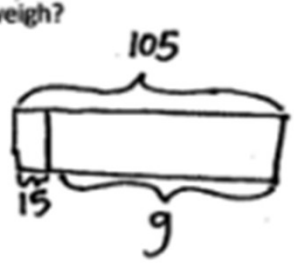

A box of 10 markers weighs 105 grams. If the empty box weighs 15 grams, how much does each marker weigh?

$g = 105 - 15$
$g = 90$ grams

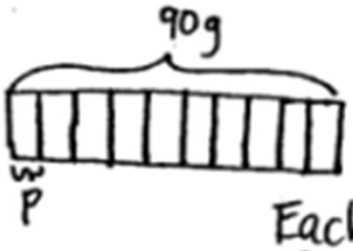

$90 \div 10 = p$
$p = 9$

Each marker weighs 9 grams.

Mr. Perez buys 3 sets of cards. Each set comes with 18 striped cards and 12 polka dot cards. He uses 49 cards. How many cards does he have left?

$18 + 12 = 30$
2 10

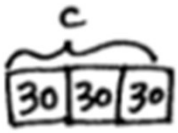

$3 \times 30 = c$
$c = 90$

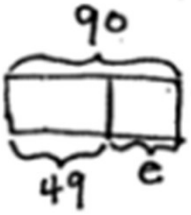

$90 - 49 = e$
40 50 1

$e = 41$

Mr. Perez has 41 cards left.

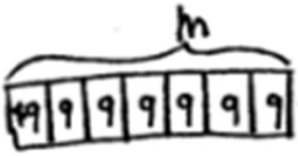

Ezra earns $9 an hour working at a book store. She works for 7 hours each day on Mondays and Wednesdays. How much does Ezra earn each week?

$m = 7 \times 9$
$= 63$

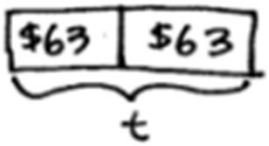

$t = 63 + 63$
$t = 126$

Ezra earns $126 each week.