NAME DATE PERIOD

Unit 8, Lesson 2: Statistical Questions

Let's look more closely at data and the questions they can help to answer.

2.1: Pencils on A Plot

1. Measure your pencil to the nearest $\frac{1}{4}$-inch. Then, plot your measurement on the class dot plot.

2. What is the difference between the longest and shortest pencil lengths in the class?

3. What is the most common pencil length?

4. Find the difference in lengths between the most common length and the shortest pencil.

NAME DATE PERIOD

2.2: What's in the Data?

Ten sixth-grade students at a school were each asked five survey questions. Their answers to each question are shown here.

data set A	0	1	1	3	0	0	0	2	1	1
data set B	12	12	12	12	12	12	12	12	12	12
data set C	6	5	7	6	4	5	3	4	6	8
data set D	6	6	6	6	6	6	6	6	6	6
data set E	3	7	9	11	6	4	2	16	6	10

1. Here are the five survey questions. Match each question to a data set that could represent the students' answers. Explain your reasoning.

   - Question 1: Flip a coin 10 times. How many heads did you get?

     Data set _____ Reason:

   - Question 2: How many books did you read in the last year?

     Data set _____ Reason:

   - Question 3: What grade are you in?

     Data set _____ Reason:

   - Question 4: How many dogs and cats do you have?

     Data set _____ Reason:

   - Question 5: How many inches are in 1 foot?

     Data set _____ Reason:

2. Discuss with a partner: How are Question 3 and Question 5 different from the other questions?

NAME DATE PERIOD

2.3: What Makes a Statistical Question?

These three questions are examples of **statistical questions**:

- What is the most common color of the cars in the school parking lot?
- What percentage of students in the school have a cell phone?
- Which kind of literature—fiction or nonfiction—is more popular among students in the school?

These three questions are not examples of statistical questions:

- What color is the principal's car?
- Does Elena have a cell phone?
- What kind of literature—fiction or nonfiction—does Diego prefer?

1. Study the examples and non-examples. Discuss with your partner:
   - How are the three statistical questions alike? What do they have in common?
   - How are the three non-statistical questions alike? What do they have in common?
   - How can you find answers to the statistical questions? How about answers to non-statistical questions?
   - What makes a question a statistical question?

   Pause here for a class discussion.

2. Read each question. Think about the data you might collect to answer it and whether you expect to see **variability** in the data. Complete each blank with "Yes" or "No."

   a. How many cups of water do my classmates drink each day?
   - Is variability expected in the data? _____
   Is the question statistical? _____

   b. Where in town does our math teacher live?
   - Is variability expected in the data? _____
   Is the question statistical? _____

NAME DATE PERIOD

c. How many minutes does it take students in my class to get ready for school in the morning?
   - Is variability expected in the data? _____
     Is the question statistical? _____

d. How many minutes of recess do sixth-grade students have each day?
   - Is variability expected in the data? _____
     Is the question statistical? _____

e. Do all students in my class know what month it is?
   - Is variability expected in the data? _____
     Is the question statistical? _____

2.4: Sifting for Statistical Questions

1. Your teacher will give you and your partner a set of cards with questions. Sort them into three piles: Statistical Questions, Not Statistical Questions, and Unsure.

2. Compare your sorting decisions with another group of students. Start by discussing the two piles that your group sorted into the Statistical Questions and Not Statistical Questions piles. Then, review the cards in the Unsure pile. Discuss the questions until both groups reach an agreement and have no cards left in the Unsure pile. If you get stuck, think about whether the question could be answered by collecting data and if there would be variability in that data.

3. Record the letter names of the questions in each pile.

   - Statistical questions:
   - Non-statistical questions:

Are you ready for more?

Tyler and Han are discussing the question, “Which sixth-grade student lives the farthest from school?”

- Tyler says, “I don’t think the question is a statistical question. There is only one person who lives the farthest from school, so there would not be variability in the data we collect.”

- Han says: “I think it is a statistical question. To answer the question, we wouldn’t

NAME DATE PERIOD

actually be asking everyone, 'Which student lives the farthest from school?' We would have to ask each student how far away from school they live, and we can expect their responses to have variability."

Do you agree with either one of them? Explain your reasoning.

NAME DATE PERIOD

Lesson 2 Summary

We often collect data to answer questions about something. The data we collect may show **variability**, which means the data values are not all the same.

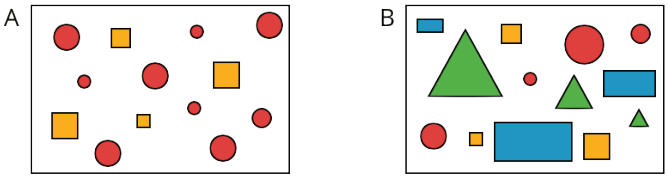

Some data sets have more variability than others. Here are two sets of figures.

Set A has more figures with the same shape, color, or size. Set B shows more figures with different shapes, colors, or sizes, so set B has greater variability than set A.

Both numerical and categorical data can show variability. Numerical sets can contain different numbers, and categorical sets can contain different categories or types.

When a question can only be answered by using data and we expect that data to have variability, we call it a **statistical question**. Here are some examples.

- Who is the most popular musical artist at your school?
- When do students in your class typically eat dinner?
- Which classroom in your school has the most books?

To answer the question about books, we may need to count all of the books in each classroom of a school. The data we collect would likely show variability because we would expect each classroom to have a different number of books.

In contrast, the question "How many books are in your classroom?" is *not* a statistical question. If we collect data to answer the question (for example, by asking everyone in the class to count books), the data can be expected to show the same value. Likewise, if we ask all of the students at a school where they go to school, that question is not a statistical question because the responses will all be the same.

Lesson 2 Glossary Terms

- variability

- statistical question

NAME DATE PERIOD

Unit 8, Lesson 2: Statistical Questions

1. Sixth-grade students were asked, "What grade are you in?" Explain why this is *not* a statistical question.

2. Lin and her friends went out for ice cream after school. The following questions came up during their trip. Select **all** the questions that are statistical questions.

   A. How far are we from the ice cream shop?
   B. What is the most popular ice cream flavor this week?
   C. What does a group of 4 people typically spend on ice cream at this shop?
   D. Do kids usually prefer to get a cup or a cone?
   E. How many toppings are there to choose from?

3. Here is a list of questions about the students and teachers at a school. Select **all** the questions that are statistical questions.

   A. What is the most popular lunch choice?
   B. What school do these students attend?
   C. How many math teachers are in the school?
   D. What is a common age for the teachers at the school?
   E. About how many hours of sleep do students generally get on a school night?
   F. How do students usually travel from home to school?

4. Here is a list of statistical questions. What data would you collect and analyze to answer each question? For numerical data, include the unit of measurement that you would use.

   a. What is a typical height of female athletes on a team in the most recent international sporting event?

   b. Are most adults in the school football fans?

   c. How long do drivers generally need to wait at a red light in Washington, DC?

NAME DATE PERIOD

5.

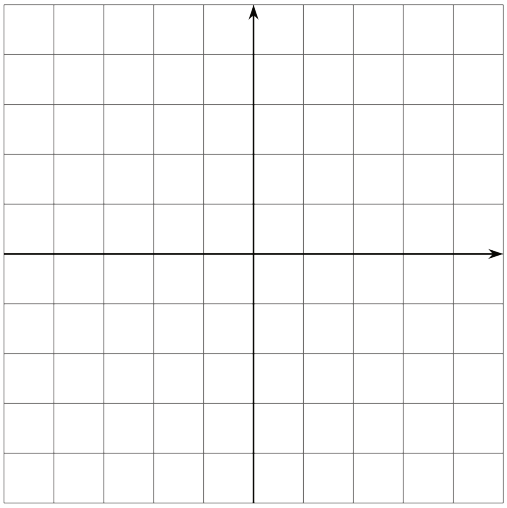

Describe the scale you would use on the coordinate plane to plot each set of points. What value would you assign to each unit of the grid?

   a. $(1, -6), (-7, -8), (-3, 7), (0, 9)$

   b. $(-20, -30), (-40, 10), (20, -10), (5, -20)$

   c. $(\frac{-1}{3}, -1), (\frac{2}{3}, -1\frac{1}{3}), (\frac{-4}{3}, \frac{2}{3}), (\frac{1}{6}, 0)$

(from Unit 7, Lesson 13)

6. Noah's water bottle contains more than 1 quart of water but less than $1\frac{1}{2}$ quarts. Let w be the amount of water in Noah's bottle, in quarts. Select **all** the true statements.

   A. w could be $\frac{3}{4}$.
   B. w could be 1.
   C. $w > 1$
   D. w could be $\frac{4}{3}$.
   E. w could be $\frac{5}{4}$.
   F. w could be $\frac{5}{3}$.
   G. $w > 1.5$

(from Unit 7, Lesson 9)

7. Order these numbers from least to greatest:

   $|-17|$ $|-18|$ -18 $|19|$ 20

(from Unit 7, Lesson 7)